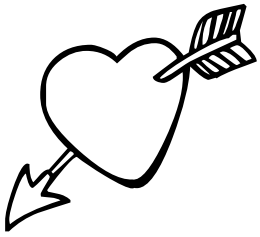

Which picture is the same as the first picture?
Which picture is different from the first picture?

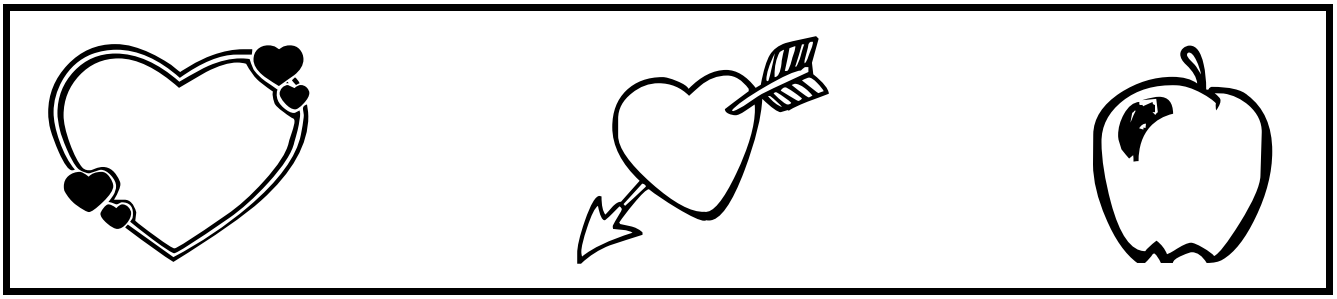

Label each pair same or different.

Which picture is equal to the first picture?
Which picture is unequal to the first picture?

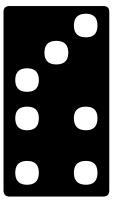

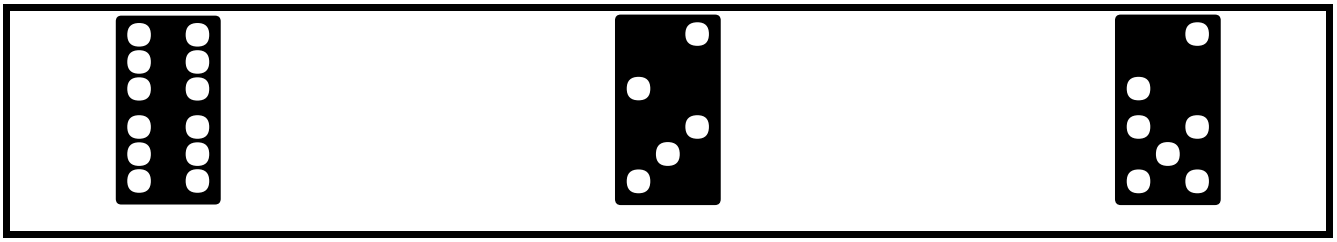

Label each pair equal or unequal

.

Which picture has more than the first picture?
Which picture has less than the first picture?
Which picture is greater than the first picture?

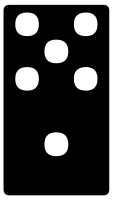

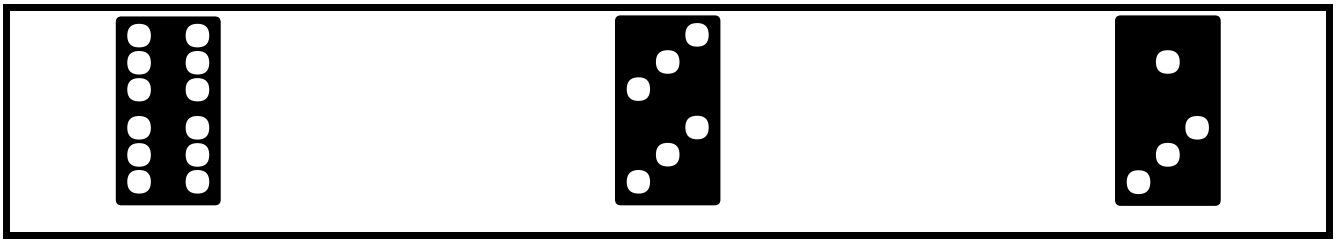

Label each lower picture as more, less, or greater.

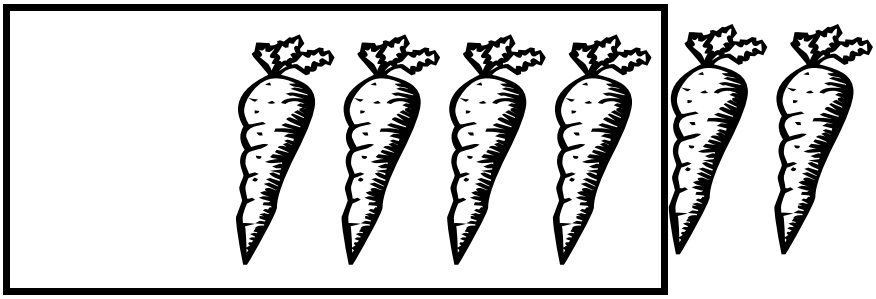

Which square has all of the carrots?

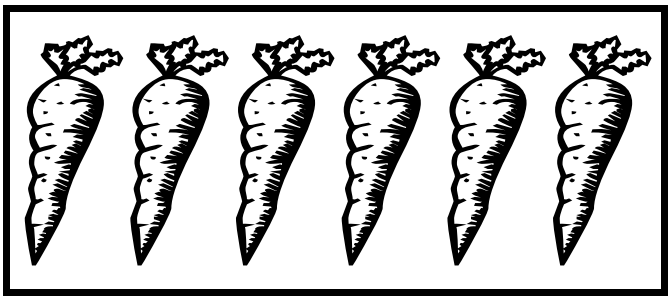

Which square has some of the carrots?
Label each box as all or some of the carrots.

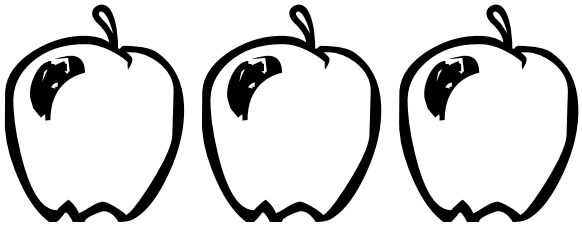

Add three more apples to the box below.
Then minus two apples from the box.

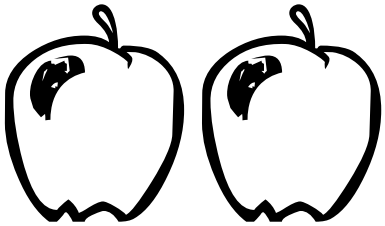

Plus two more apples to the box below.
Then subtract / take away one apple from the box.

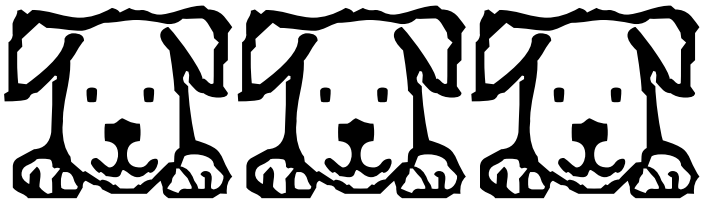

Which box of puppies has zero / none?

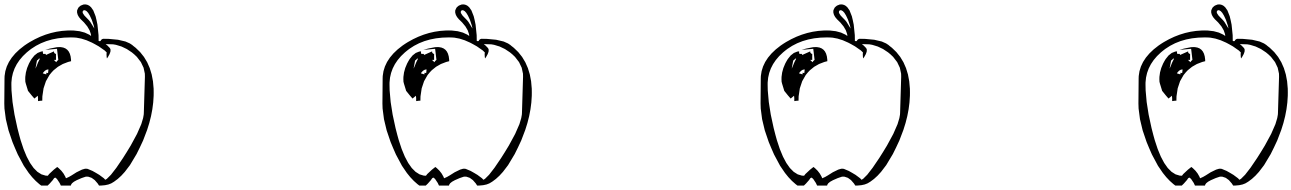

How many puppies are in each box?